Addition Word Problems

Add the numbers to find out how many in total!

1

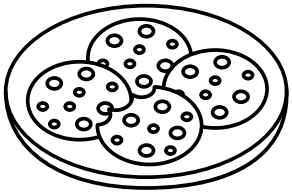

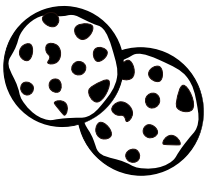

Liya has 4 cookies. Her brother gave her ____ more.

Now she has _____ cookies altogether

2

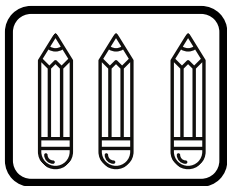

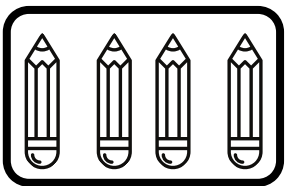

Tom had 3 pencils. His friend gave him _____ more.

Now Tom has_____ pencils altogether.

3

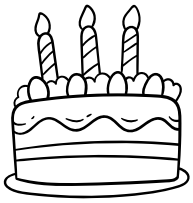

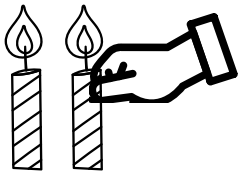

Mia put 4 candles on her birthday cake. Her mom added____ more. Now there are ___candles on the cake.

4

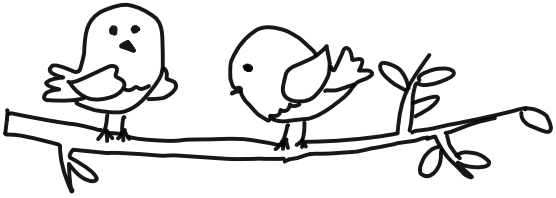

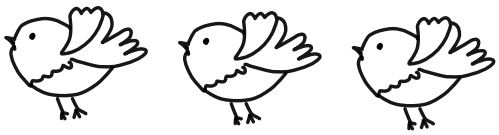

There were 5 birds on the tree. ____ more birds joined them. Now there are ____ birds on the tree